OCR
Oxford Cambridge and RSA

H

Monday 13 June 2022 – Morning

GCSE (9–1) Mathematics

J560/06 Paper 6 (Higher Tier)

Time allowed: 1 hour 30 minutes

You must have:
- the Formulae Sheet for Higher Tier (inside this document)

You can use:
- a scientific or graphical calculator
- geometrical instruments
- tracing paper

Please write clearly in black ink. **Do not write in the barcodes.**

Centre number | | | | | | Candidate number | | | | |

First name(s) _____

Last name _____

INSTRUCTIONS
- Use black ink. You can use an HB pencil, but only for graphs and diagrams.
- Write your answer to each question in the space provided. If you need extra space, use the lined pages at the end of this booklet. The question numbers must be clearly shown.
- Answer **all** the questions.
- Where appropriate, your answers should be supported with working. Marks might be given for using a correct method even if your answer is wrong.
- Use the π button on your calculator or take π to be 3.142 unless the question says something different.

INFORMATION
- The total mark for this paper is **100**.
- The marks for each question are shown in brackets **[ ]**.
- This document has **20** pages.

ADVICE
- Read each question carefully before you start your answer.

© OCR 2022 [601/4606/0]
DC (PQ/SG) 300050/3
OCR is an exempt Charity

Answer **all** the questions.

1 A student rolls two fair four-sided dice each numbered 1, 2, 3 and 4.
They add the two scores together.

(a) Complete the sample space diagram to show the possible outcomes from the dice.

Second dice

First dice	Total	1	2	3	4
	1	2			
	2				
	3				
	4				8

[2]

(b) Find the probability that the student gets an even total.

(b) ..... **[1]**

(c) Find the probability that the student gets the same score on each dice.

(c) ..... **[1]**

2 The circumference of a circle is 23 cm.

Show that the area of the circle is 42.1 cm^2, correct to **3** significant figures. **[4]**

© OCR 2022

3 Light from the Sun travels 1 kilometre in 3.3×10^{-6} seconds.
The distance from the Sun to the Earth is 1.5×10^{8} kilometres.

How long does it take light to travel from the Sun to the Earth?
Give your answer in minutes and seconds.

..... minutes ..... seconds **[4]**

4 You are given that

$$\frac{10a^{k} \times a^{8}}{ma^{5}} = \frac{2a^{7}}{5}$$

where k and m are integers.

Find the value of k and the value of m.

$k =$ ..... and $m =$ ..... **[4]**

© OCR 2022

5 In each row of the table there are two triangles.

State whether the two triangles are congruent or not.
If they are congruent state a reason from SSS, SAS, ASA or RHS.

Triangles	Congruent (yes/no)	Reason (SSS/SAS/ASA/RHS)
Not to scale 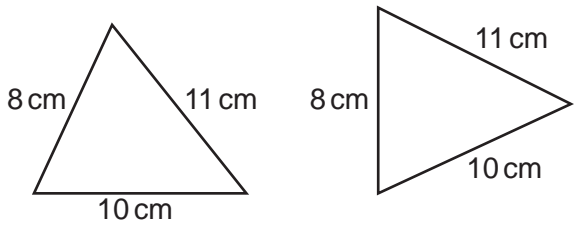		
Not to scale 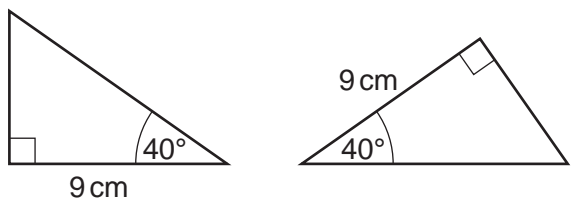		
Not to scale 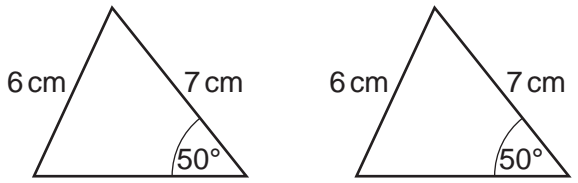		

[3]

© OCR 2022

6 The mass of a stone is 680 g.
The density of the stone is $1.6\,g/cm^3$.

(a) Work out the volume of the stone.

(a) ..... cm^3 **[2]**

(b) Write $1.6\,g/cm^3$ in kg/m^3.

(b) ..... kg/m^3 **[1]**

7 **(a)** Multiply out and simplify.

$(x-4)(x+5)$

(a) ..... **[2]**

(b) Factorise.

$x^2 - 25$

(b) ..... **[1]**

© OCR 2022

8 1600 fish are released into a new lake which has no fish.
The number of fish is expected to increase by 5% each year.

(a) The table shows the expected number of fish in the lake at the end of 1 year and at the end of 2 years.

Complete the table.
Round your answers to the nearest integer.

Years after release	0	1	2	3	4
Expected number of fish	1600	1680	1764		

[3]

(b)

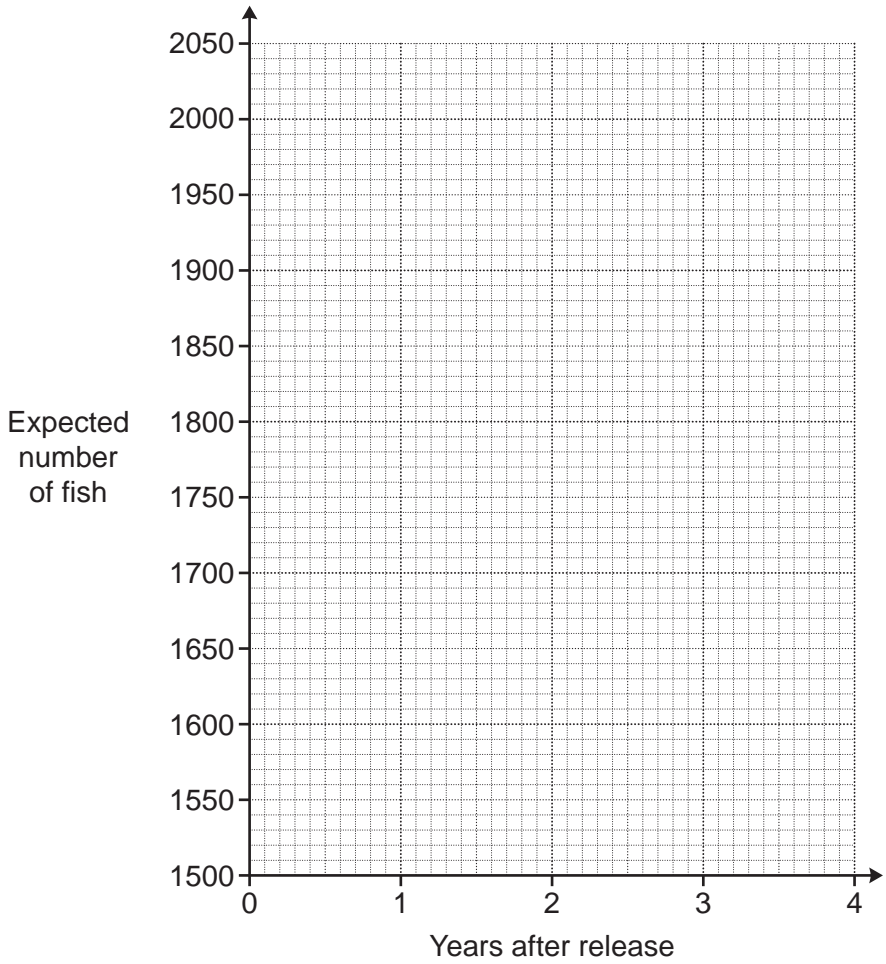

Use the table to draw a suitable graph to show the expected number of fish in the lake.

[3]

© OCR 2022

(c) A maximum of 2000 fish can live in the lake.

What effect would you expect this to have on the shape of your graph after 4 years?

.....

.....

..... **[2]**

9 A garage is trying to sell a car.
The price of the car is normally £18 000.
In a sale, the price of the car is reduced by 30%.
As a special offer, the sale price is then reduced by r%.
The special offer price is £9450.

Find the value of r.
You must show your working.

$r =$ ..... **[5]**

© OCR 2022

10

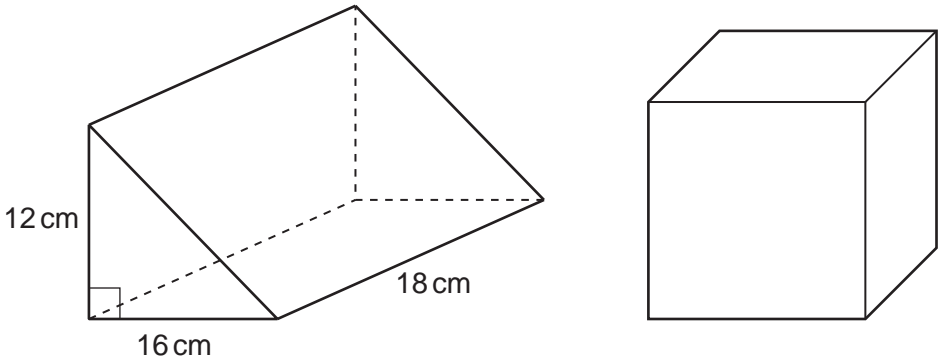

The diagram shows a triangular prism and a cube.
The ends of the prism are right-angled triangles with base 16 cm and height 12 cm.
The prism is 18 cm long.

The volume of the prism is equal to the volume of the cube.

Find the **surface area of the cube**.
You must show your working.

..... cm^2 **[6]**

© OCR 2022

11 Amir, Beth and Charlie work in a cafe.
Customers give spare change as tips.
At the end of each week, Amir, Beth and Charlie share the total amount of tips between them in the ratio matching the number of hours they worked that week.

This week:

- Amir's share of the tips was £25.40.
- Beth worked twice as many hours as Amir.
- Charlie worked 5 more hours than Amir.
- The total hours worked by Amir, Beth and Charlie was 85 hours.

Calculate the total amount of tips received this week.
You must show your working.

£ ..... **[6]**

© OCR 2022

12

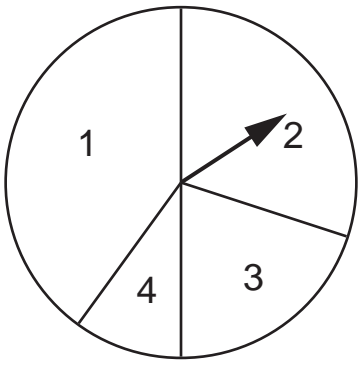

A student has a spinner with sectors numbered 1, 2, 3 and 4.

The table shows the probability of each score.

Score	1	2	3	4
Probability	0.4	0.3	0.2	0.1

The student spins the spinner twice.

Calculate the probability that the student gets the same score on each spin.

..... **[4]**

© OCR 2022

13 A car registration plate has two letters, a number from 10–99 and three letters.
For example:

AB56 CDE

The letters I and O are not used, leaving 24 possible letters.

Show that there are approximately 720 million possible car registration plates of this form. **[4]**

14

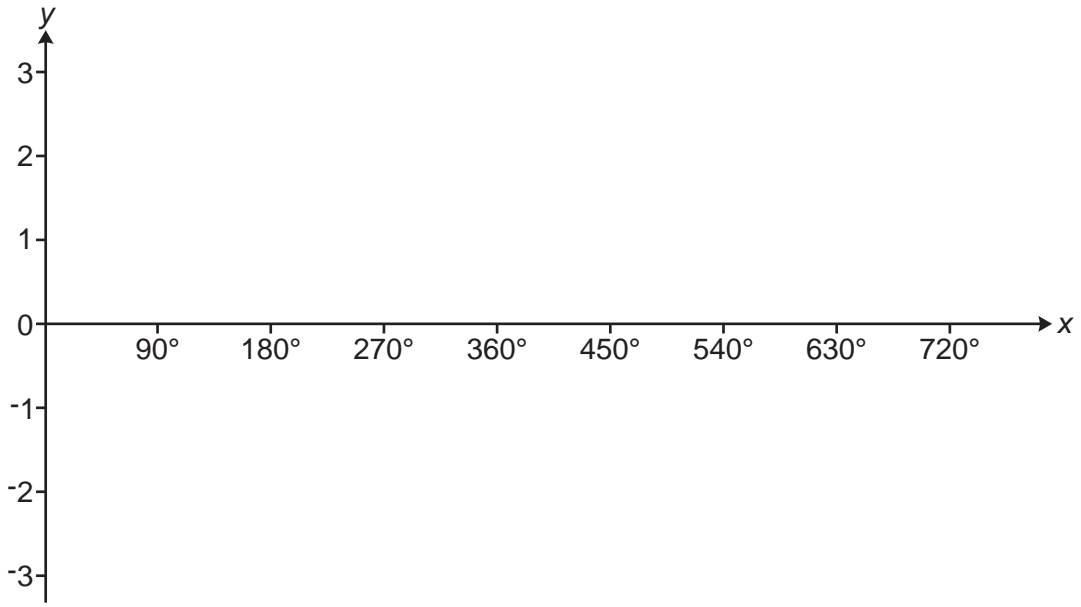

Sketch the graph of $y = \cos x - 1$ for $0° \leqslant x \leqslant 720°$.

[3]

© OCR 2022

15 80 cyclists take part in a race.
A summary of their times is shown in the table.

Time (t minutes)	Frequency
$20 < t \leqslant 25$	5
$25 < t \leqslant 30$	15
$30 < t \leqslant 35$	24
$35 < t \leqslant 40$	25
$40 < t \leqslant 45$	7
$45 < t \leqslant 50$	4

(a) Complete the cumulative frequency table.

Time (t minutes)	Cumulative frequency
$t \leqslant 25$	5
$t \leqslant 30$	
$t \leqslant 35$	
$t \leqslant 40$	
$t \leqslant 45$	
$t \leqslant 50$	

[2]

© OCR 2022

(b)

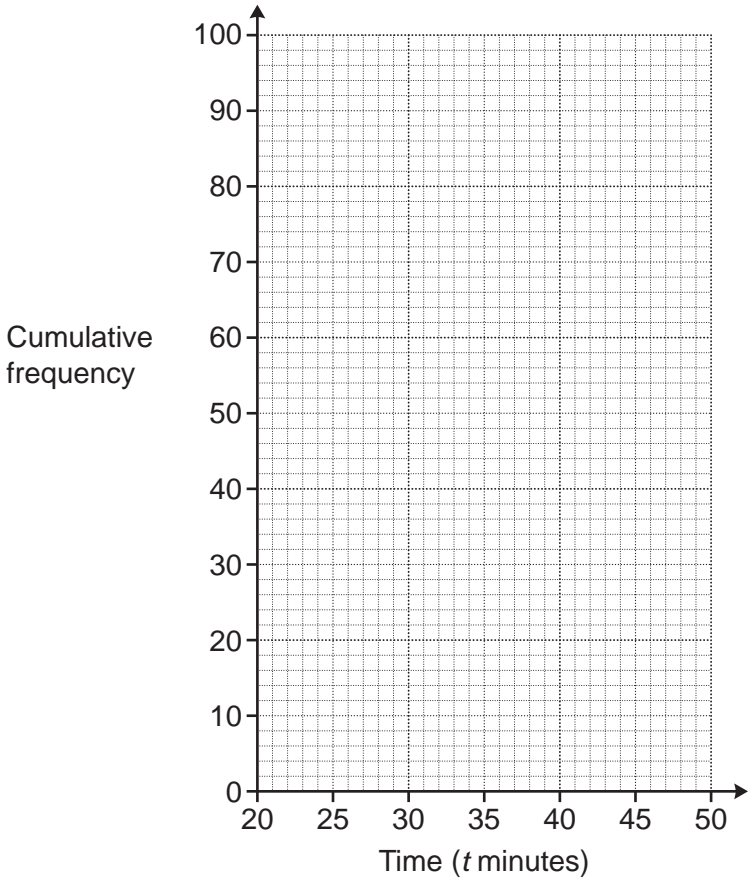

Draw the cumulative frequency graph to show the information.

[3]

(c) Reece makes two comments about the times taken to complete the race.

For each comment, decide if Reece is right or wrong and give a reason for your answer.

(i) $\frac{3}{4}$ of the 80 cyclists took more than 30 minutes to complete the race.

Reece is ..... because .....

.....

..... **[2]**

(ii) The longest time that any of the 80 cyclists took to complete the race must have been 50 minutes.

Reece is ..... because .....

..... **[1]**

© OCR 2022

16

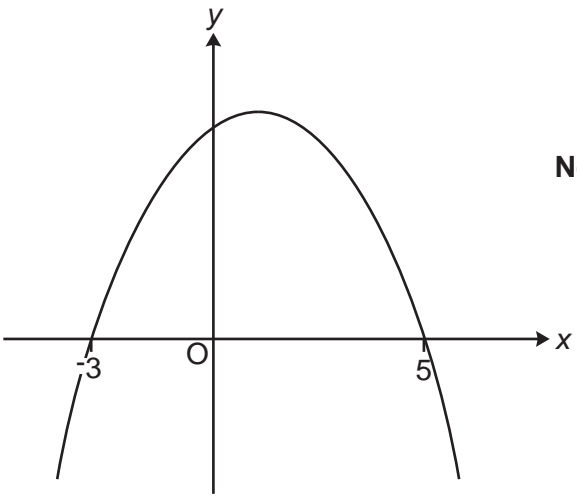

Frankie sketches this quadratic graph.

Not to scale

Frankie says

The y-intercept is 15.

(a) Show that what Frankie says could be correct. **[3]**

(b) Explain why what Frankie says may **not** be correct.

.....

.....

.....

..... **[2]**

© OCR 2022

17 Blake is asked to write 15 552 000 000 as a product of prime factors in index form.
Blake writes

$15552000000 = 2^7 \times 5^6 \times 6^5$.

(a) Explain Blake's mistake.

.....

.....

..... **[1]**

(b) Write 15 552 000 000 as a product of prime factors in index form.

(b) ..... **[2]**

(c) You are given that $140000 = 2^5 \times 5^4 \times 7$.

Find the highest common factor (HCF) of 15 552 000 000 and 140 000.

(c) ..... **[2]**

© OCR 2022

18

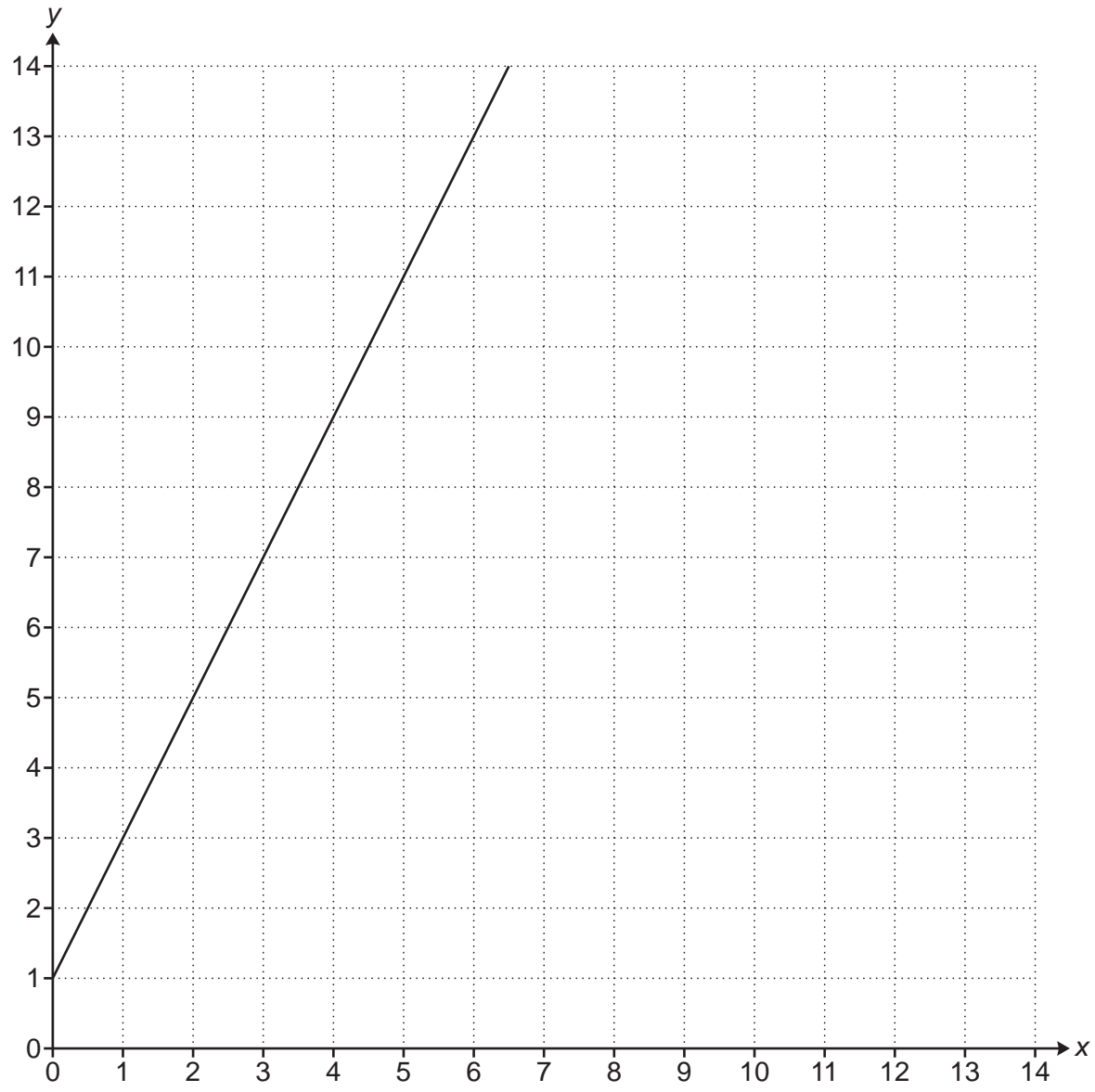

The graph of $y = 2x + 1$ is drawn on this one centimetre grid.

The region **R** satisfies these inequalities.

$y \leqslant 2x + 1$
$y \geqslant 5$
$x + y \leqslant 13$

Show that the area of region **R** is $12\,\text{cm}^2$. **[6]**

© OCR 2022

19 **(a)** Write $x^2 - 8x + 9$ in the form $(x - a)^2 - b$.

(a) ..... **[3]**

(b) Use your answer from part **(a)** to solve.

$x^2 - 8x + 9 = 0$

Give your answers in exact form.
You must show your working.

(b) $x =$ ..... or $x =$ ..... **[2]**

© OCR 2022

20 Two pyramids, A and B, are mathematically similar.

Pyramid A has surface area $12\,cm^2$ and volume $8\,cm^3$.
Pyramid B has surface area $75\,cm^2$.

Work out the volume of pyramid B.
You must show your working.

..... cm^3 **[4]**

© OCR 2022

21

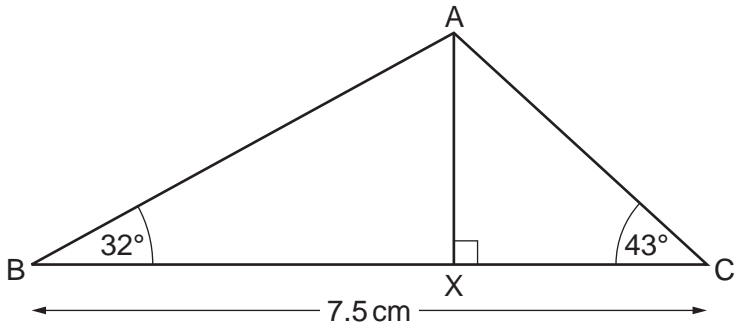

The diagram shows triangle ABC.
X lies on BC such that angle AXC = 90°.

Not to scale

BC = 7.5 cm, angle ABC = 32° and angle ACB = 43°.

Work out length AX.
You must show your working.

..... cm **[6]**

END OF QUESTION PAPER

© OCR 2022

ADDITIONAL ANSWER SPACE

If additional space is required, you should use the following lined page(s). The question number(s) must be clearly shown in the margin(s).

OCR
Oxford Cambridge and RSA

Copyright Information

OCR is committed to seeking permission to reproduce all third-party content that it uses in its assessment materials. OCR has attempted to identify and contact all copyright holders whose work is used in this paper. To avoid the issue of disclosure of answer-related information to candidates, all copyright acknowledgements are reproduced in the OCR Copyright Acknowledgements Booklet. This is produced for each series of examinations and is freely available to download from our public website (www.ocr.org.uk) after the live examination series.

If OCR has unwittingly failed to correctly acknowledge or clear any third-party content in this assessment material, OCR will be happy to correct its mistake at the earliest possible opportunity.

For queries or further information please contact The OCR Copyright Team, The Triangle Building, Shaftesbury Road, Cambridge CB2 8EA.

OCR is part of Cambridge University Press & Assessment, which is itself a department of the University of Cambridge.

© OCR 2022